COLLEGE of CHARLESTON

MATH MEET 2020

Fractal Dimension Sprint Problems

Find the dimension of each of the following fractals. Give exact answers, as in $\frac{\ln 3}{\ln 2}$.

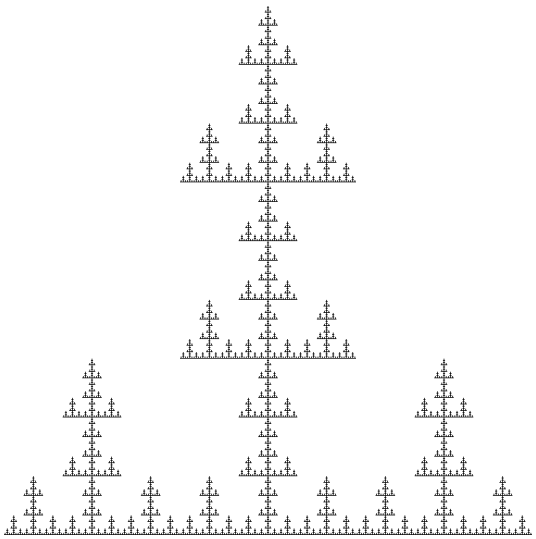

$\frac{\ln 5}{\ln 3}$

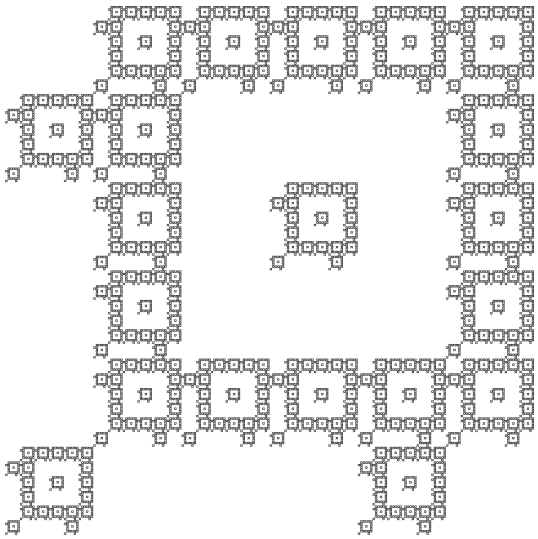

$\frac{\ln 20}{\ln 6}$

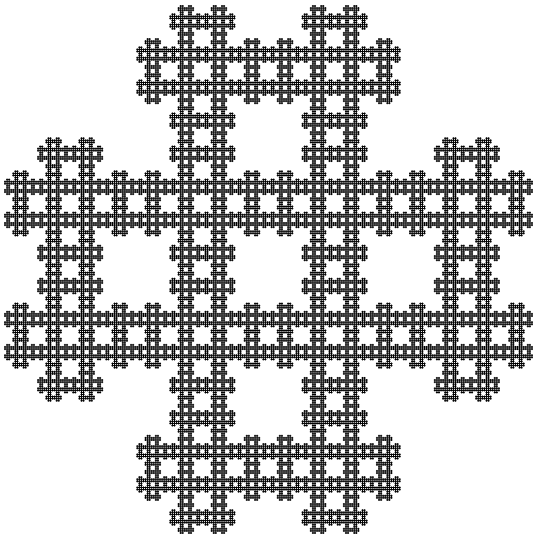

$\frac{\ln 12}{\ln 4}$

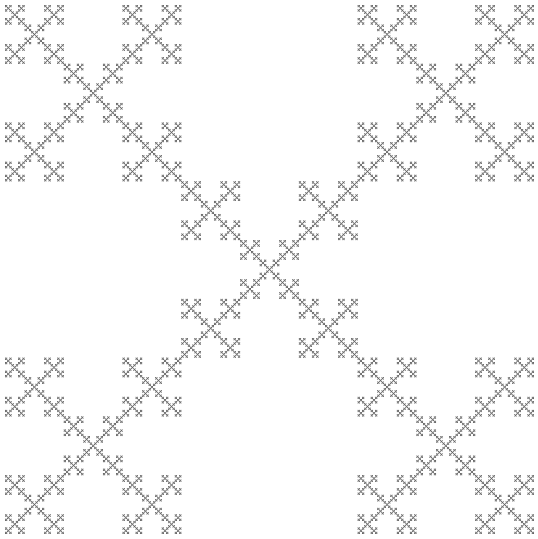

$\frac{\ln 5}{\ln 3}$

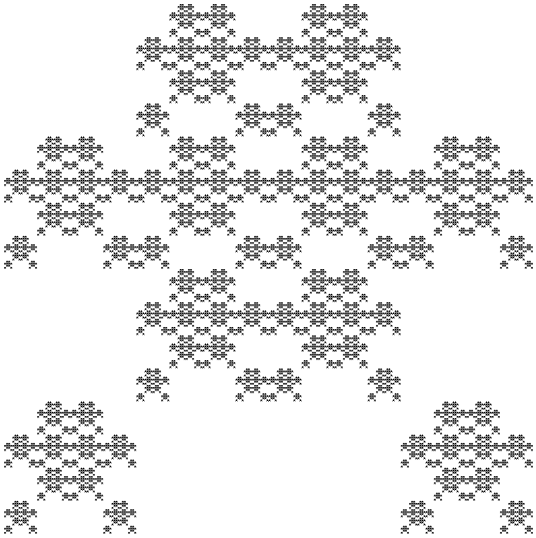

$$\frac{\ln 10}{\ln 4}$$

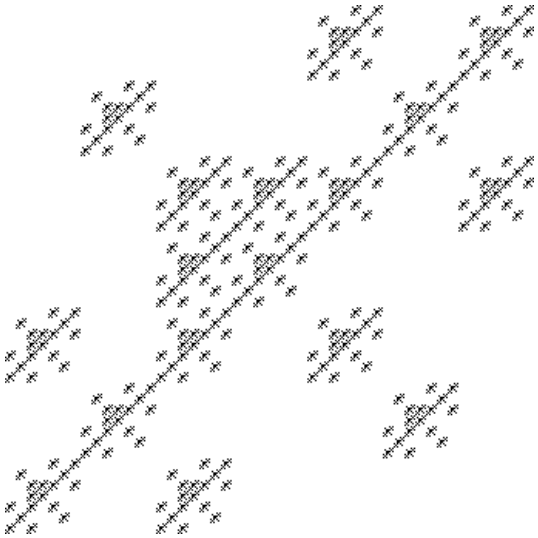

$$\frac{\ln 17}{\ln 7}$$

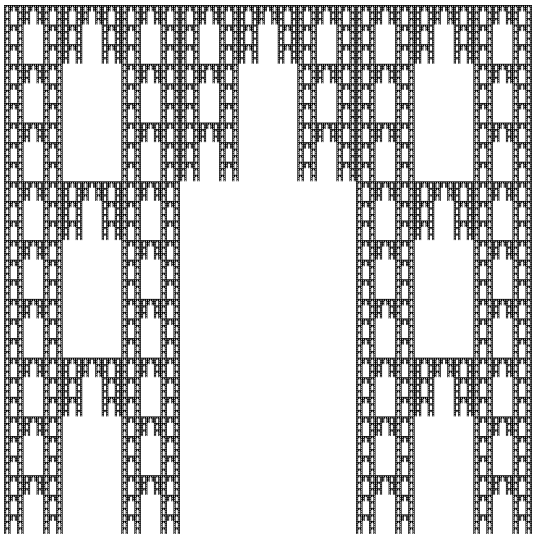

$$\frac{\ln 7}{\ln 3}$$

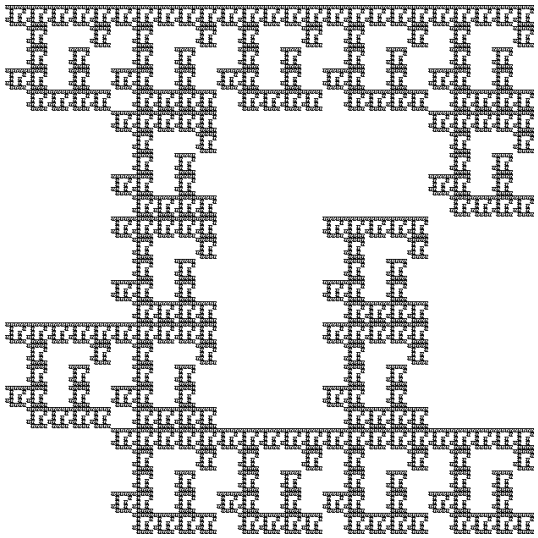

$$\frac{\ln 16}{\ln 5}$$

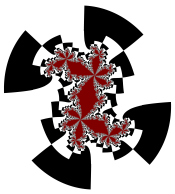